Canonbury Home Learning

Year 5 Maths

Steppingstone activity

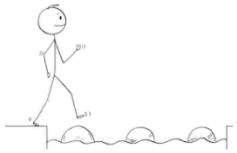

Summer week 5 Lesson 1 – 18.05.20

LO: To calculate the area of rectangles.

Success Criteria:

1. First find the width of your rectangle.
2. Now find the length of the rectangle
3. Now calculate length x width
4. Remember your units for area are cm^2

Model

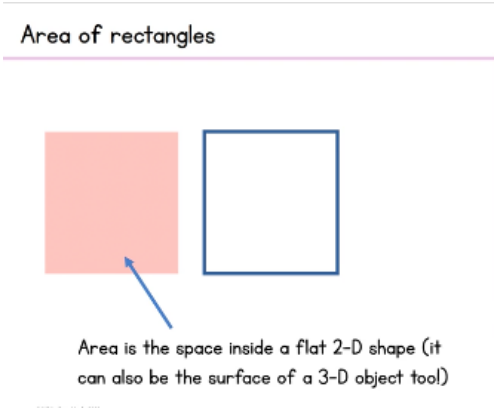

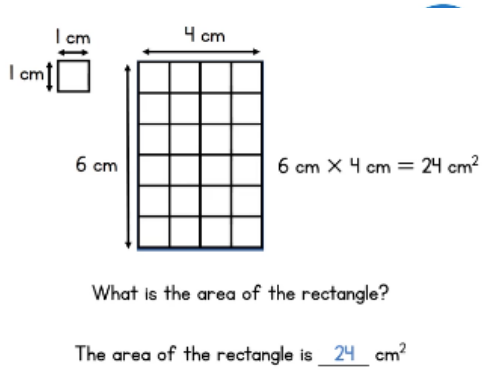

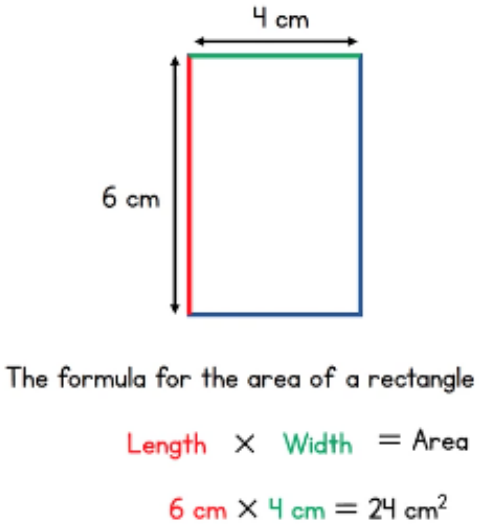

Now find these areas:

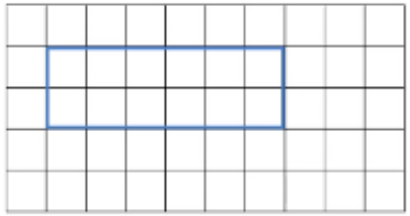

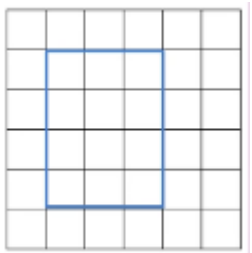

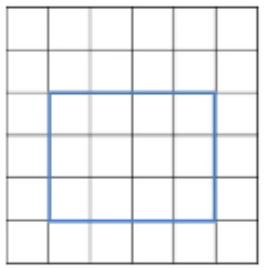

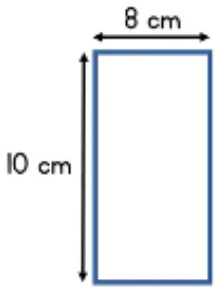

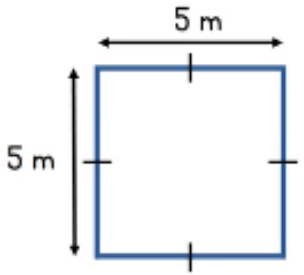

Make up some of your own.

Year 5 Maths

Summer week 5 Lesson 1 – 18.05.20
LO: To calculate the area of rectangles.
Success Criteria:

1. First find the width of your rectangle.
2. Now find the length of the rectangle
3. Now calculate length x width
4. Remember your units for area are cm^2

Model:

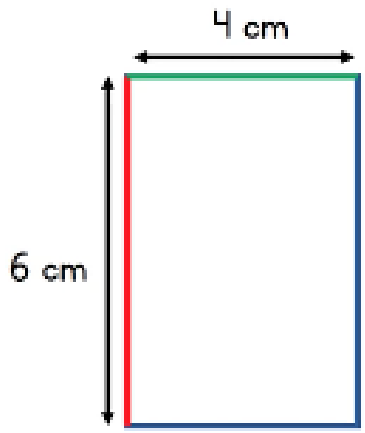

The formula for the area of a rectangle

Length × Width = Area

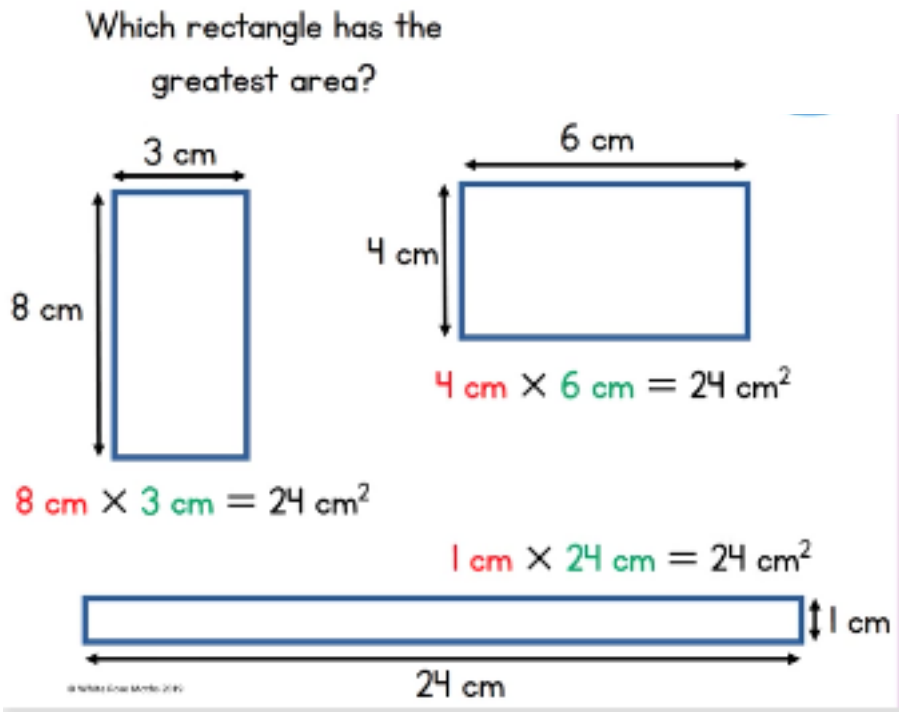

$6\ cm \times 4\ cm = 24\ cm^2$

Canonbury Home Learning

Year 5 Maths

Summer week 5 Lesson 1 – 19.05.20

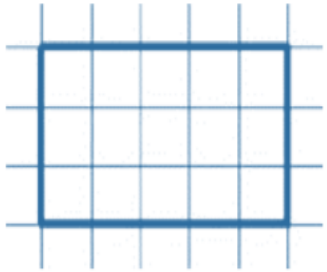

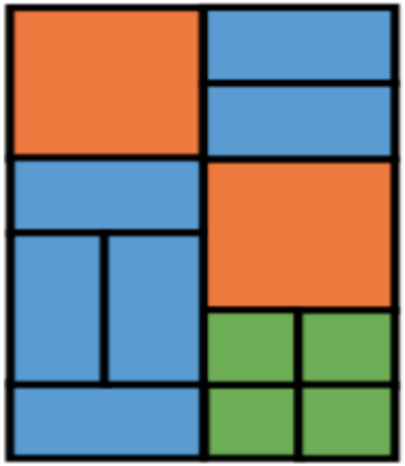

What is the area of this shape if:

- each square is 2 cm in length?
- each square is 3.5 cm in length?

Each orange square has an area of 24 cm².

Calculate the total orange area.

Calculate the blue area.

Calculate the green area.

What is the total area of the whole shape?

True or False?

If you cut off a piece from a shape, you reduce its area and perimeter.

Draw 2 examples to prove your thinking.

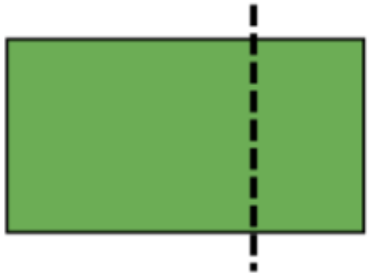

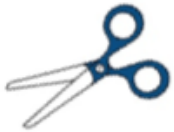

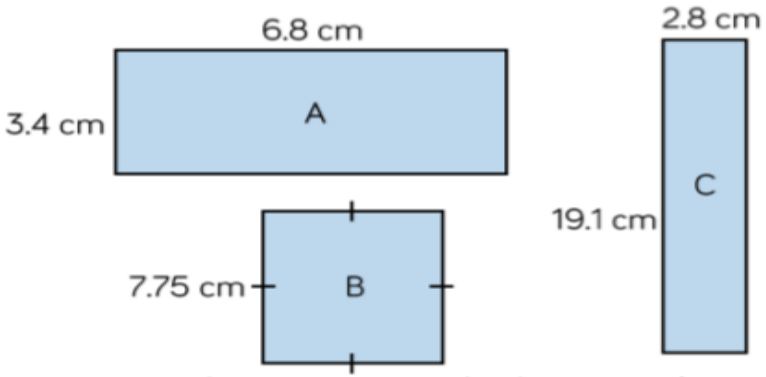

Estimate the area of each shape and then order from largest to smallest.

Mo buys a house with a small back garden, which has an area of 12 m².

His house lies in a row of terraces, all identical.

If there are 15 terraced houses altogether, what is the total area of the garden space?