Canonbury Home Learning

Year 6 Maths

Developing/ Expected/ Greater depth activity

Lesson 4

LO: TBAT complete a code breaking task using the directions on a compass.

Task: This week you will be trying to solve a murder mystery.

Success Criteria:

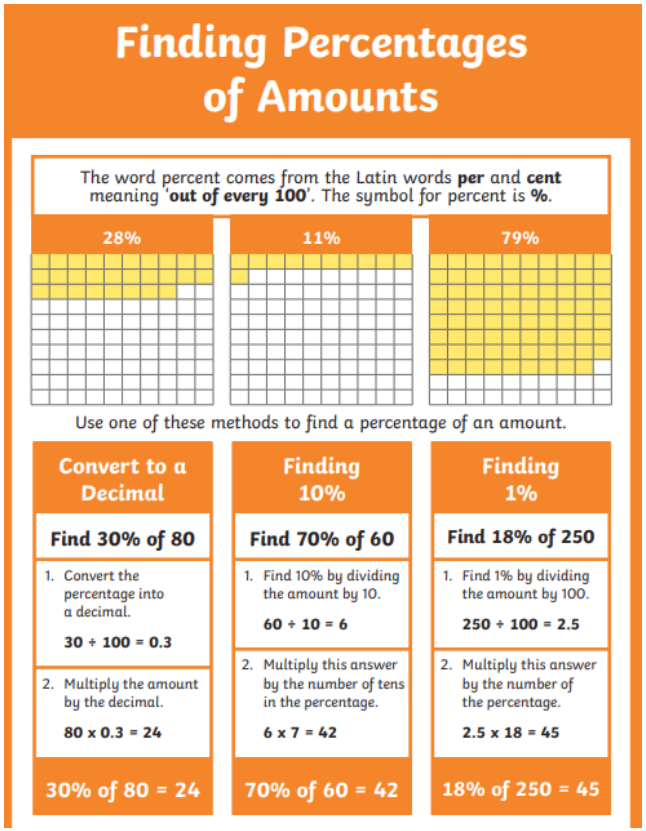

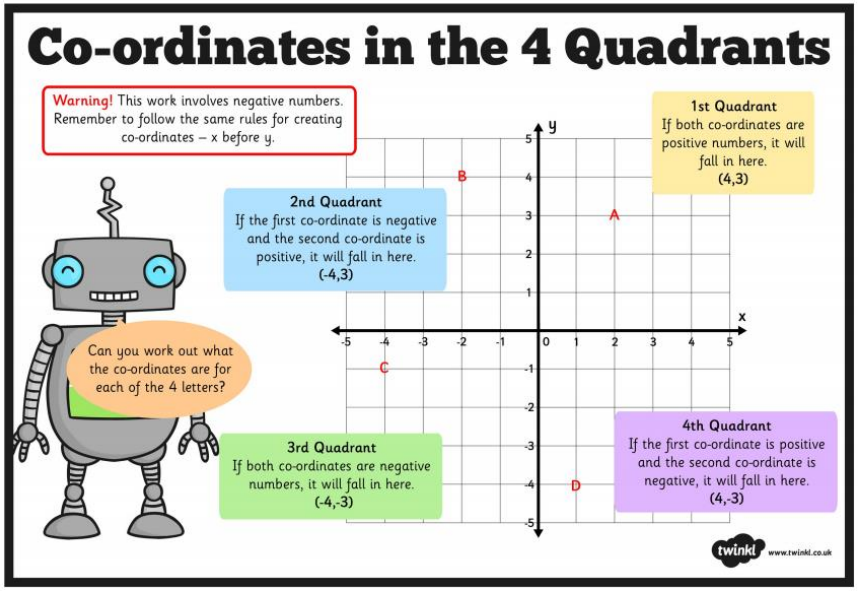

1. **Read the task.**
2. **Use north, east, south or west to find the appropriate letters for the next clue.**

Canonbury Home Learning

Year 6 Maths

Main activity

Task 1

Problem solving

Use percentages to solve the following questions.

Q1.

Salt

(a)

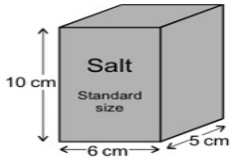

What is the volume of this **standard size** box of salt?

(b) What is the volume of this **special offer** box of salt, which is **20% bigger**?

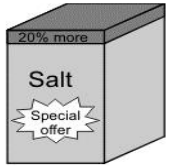

The **standard size** box contains enough salt to fill up **10** salt pots

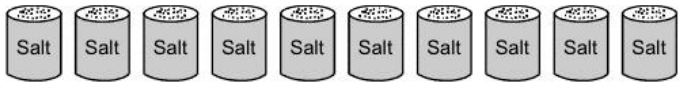

(c) How many salt pots may be filled up from the **special offer** box of salt?

Q2.

Grace made purple paint by mixing three colours.
50% was red.
30% was blue
and the rest was white.

What percentage of the purple paint was white?

Task 2

Arithmetic

9	−8 − 5 =
10	36 + 22 × 4 =
11	60 × 90 − 80 =
12	48,000 ÷ 80 =
13	91.37 × 6
14	94.37 + 8.184 =
15	99,999 + 50 =

Task 3

Project

Murder mystery

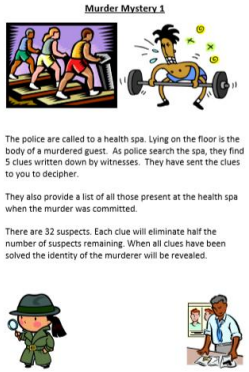

Task below.

The Suspects

Forename	Surname	Sex	Right / left	Usually wears hat	Hair	Driver ?	Guilty
Coutney	Brown	F	Right	Yes	Dark	No	
Sarah	Perkins	F	Right	Yes	Fair	No	
Callum	Rogers	M	Right	Yes	Dark	No	
Simon	Temple	M	Left	No	Dark	Yes	
Greta	Harrup	F	Right	No	Dark	Yes	
Sally	Fisher	F	Left	No	Fair	No	
Frank	Beech	M	Left	Yes	Red	Yes	
Chelsea	Bridges	F	Left	Yes	Red	Yes	
Orla	Smith	F	Right	No	Red	Yes	
Tim	Garner	M	Right	No	Red	Yes	
Ruth	Jameson	F	Left	Yes	Dark	Yes	
Mark	Hitchkins	M	Right	Yes	Dark	Yes	
Carol	Smithkins	F	Left	Yes	Dark	No	
India	Jones	F	Left	No	Dark	No	
Tom	Walker	M	Right	No	Dark	Yes	
Charlotte	Twiddle	F	Left	Yes	Fair	No	
Chardonay	Hogg	F	Right	Yes	Dark	Yes	
Abdirahman	Mustafa	M	Left	Yes	Fair	No	
Becky	Sands	F	Right	No	Fair	No	
James	Wren	M	Left	Yes	Dark	Yes	
Saskia	Riggles	F	Right	No	Dark	No	
Harry	Pitcher	M	Right	No	Fair	No	
Jack	Turnip	M	Right	No	Dark	No	
Jake	Griggle	M	Left	No	Red	Yes	
Fiona	Gibson	F	Left	No	Dark	Yes	
Faisal	Iqbal	M	Right	Yes	Red	Yes	
Sam	Sprat	M	Right	Yes	Fair	No	
Ian	Dent	M	Left	No	Fair	No	
Jim	Begler	M	Left	Yes	Dark	No	
Amina	Khan	F	Left	No	Red	Yes	
Gavin	Redrup	M	Left	No	Dark	No	
Beth	Walters	F	Right	Yes	Red	Yes	

Q3.

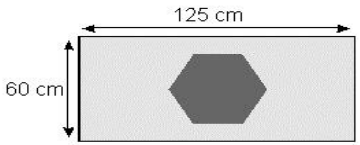

Here is a flag.

What is the **area** of **this flag**?

20% of the flag is blue.

What **area** of the flag is **blue**?

Q4.

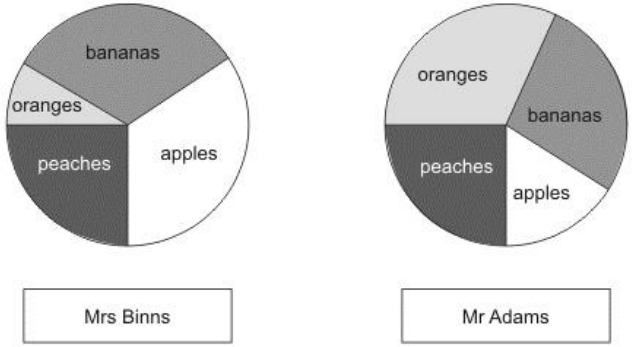

Some children work out how much money two shopkeepers get from selling fruit.

They use pie charts to show this.

Mrs Binns gets **£350** selling **bananas.**

Estimate how much she gets selling **oranges.**

Mrs Binns gets a total of £1000 and Mr Adams gets a total of £800

Estimate how much **more** Mrs Binns gets than Mr Adams for selling **peaches**.

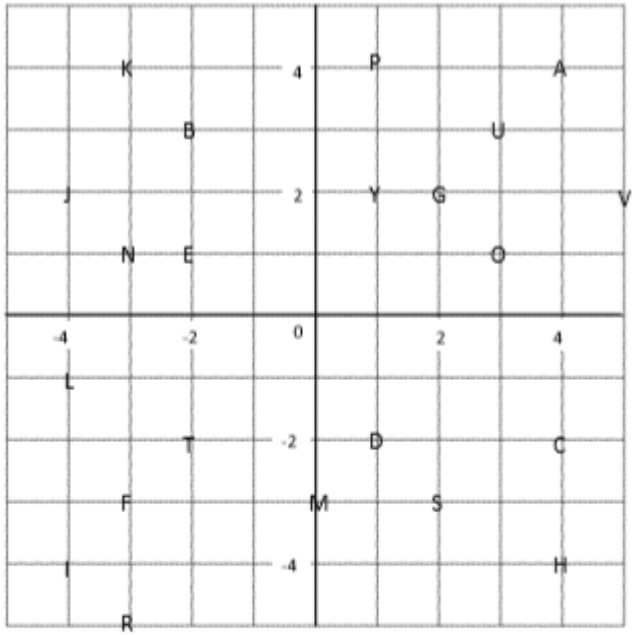

Clue 4 – It's time to co-ordinate your investigation.

(0,-3) (3,3) (-3,-5) (1,-2) (-2,1) (-3,-5) (-2,1) (-3,-5) (1,-2)

(-3,-5) (3,1) (5,2) (-2,1)(3,1) (-3,-3) (-3,-3) (-4,-4) (-3,1) (4,4)

(-3,-5) (-2,1) (1,-2) (4,-2) (4,4) (-3,-5)