Canonbury Home Learning

Year 5 Maths

Steppingstone activity

Summer week 5 Lesson 4 – 21.05.20

LO: To measure angles in degrees

Model

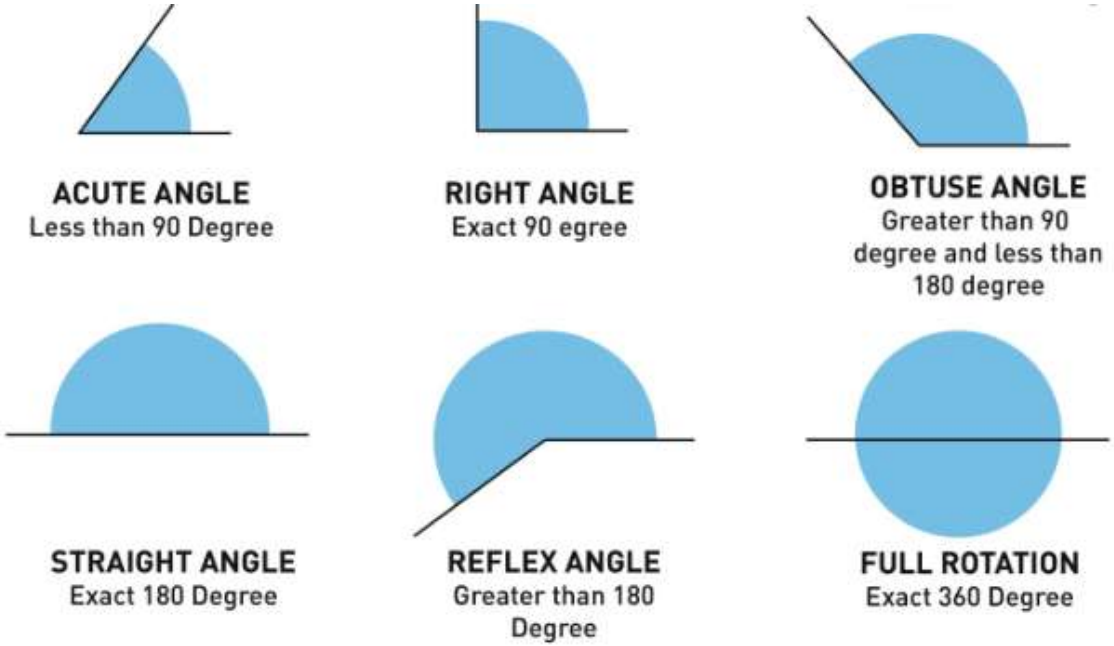

Now complete these:

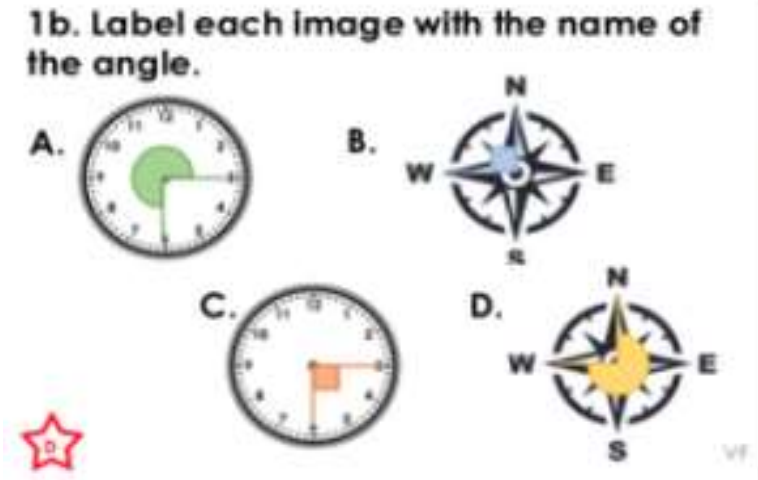

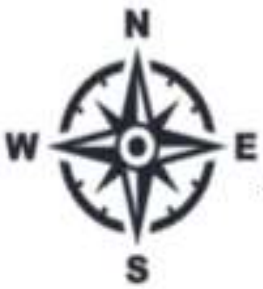

How many degrees will I move through if I turn from N to W clockwise?

How many degrees will I move through if I turn from S to W clockwise?

. How many degrees will I move through if I turn from NE to N anti-clockwise?

Canonbury Home Learning

Year 5 Maths

Summer week 5 Lesson 4 – 21.05.20

LO: To measure angles in degrees

Model:

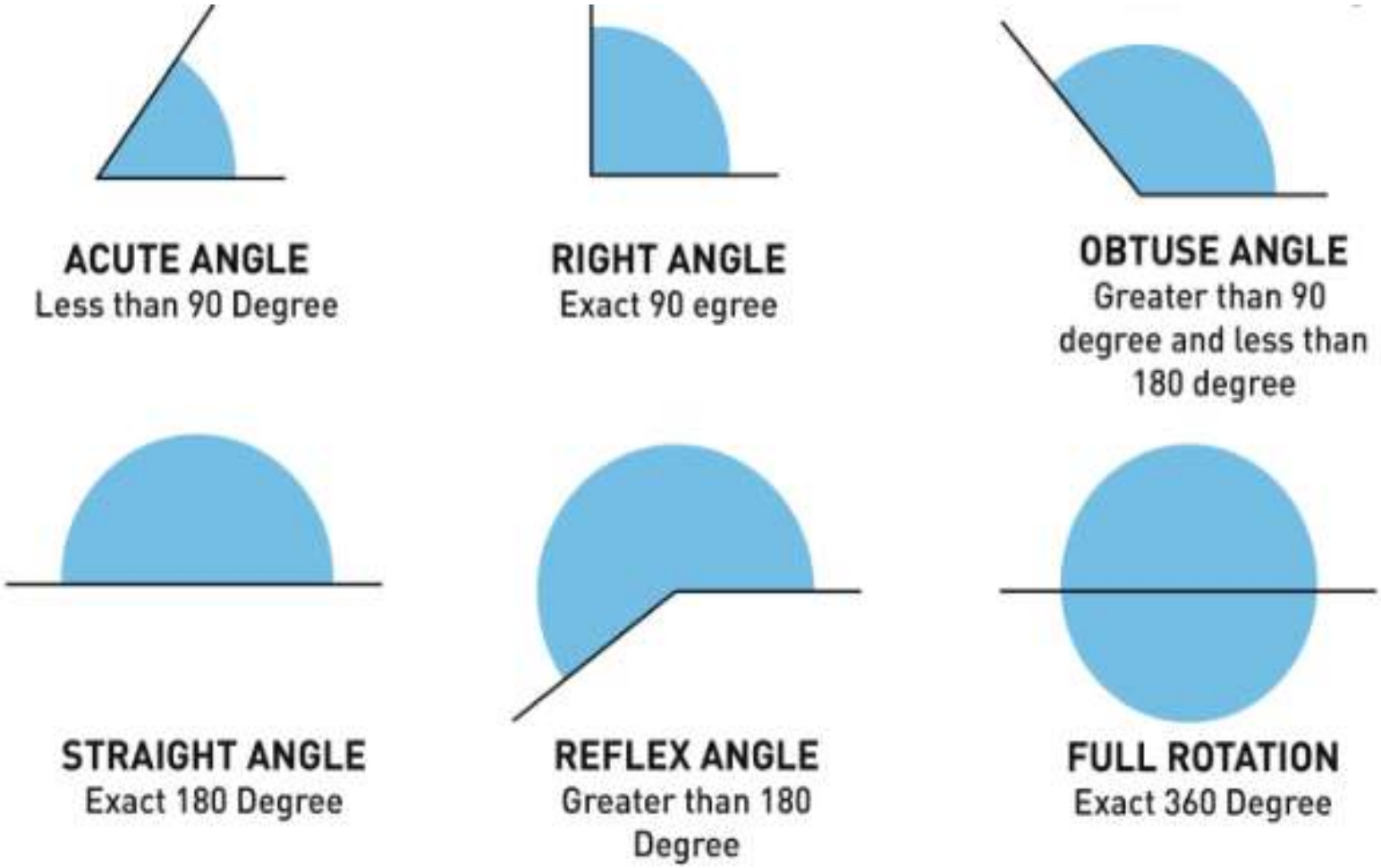

Canonbury Home Learning

Year 5 Maths

Summer week 4 Lesson 1 – 11.05.20

Task 1

6a. Label each image with the name of the angle.

A.

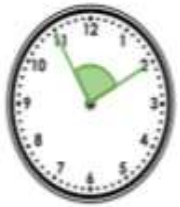

B.

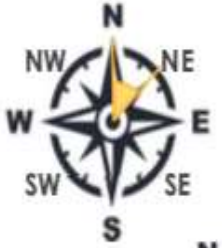

C.

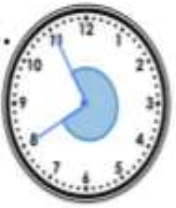

D.

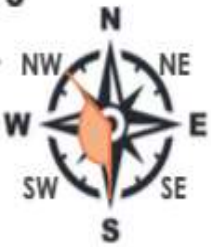

8a.

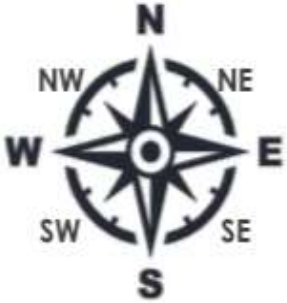

How many degrees will I move through if I turn from NE to N anti-clockwise?

Task 2

11a. Label each image with the name of the angle.

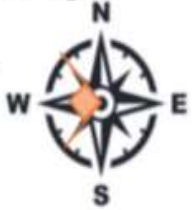

A.

B. Minute hand moves from 5 to 15 clockwise

C. Minute hand moves from 4 to 9 clockwise.

D. SW to N clockwise

11b. Label each image with the name of the angle.

A.

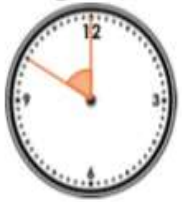

B. Minute hand moves from 7 to 12 clockwise.

C. SW to NW anti-clockwise

D. SE to NE anti-clockwise

Task 3

9b.

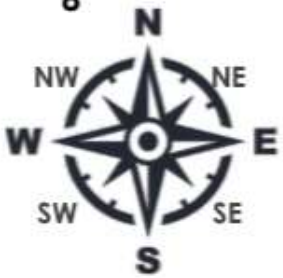

How many $\frac{1}{8}$ turns are equal to 270°?

9a.

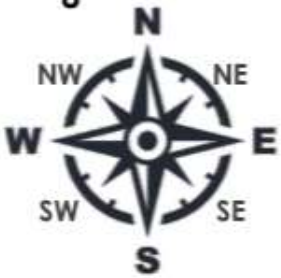

How many $\frac{1}{8}$ turns are equal to 180°?

10a. Use >, < or = to complete the equation.

135° ☐ $\frac{3}{8}$ turn