Canonbury Home Learning

Year 6 Maths

Developing/ Expected/ Greater depth activity

Lesson 5

LO: TBAT identify patterns in number sequences.

Task: To complete short activities relating to numbers and patterns.

Success Criteria:

1. **Read the question.**
2. **Use the grids provided to answer the questions.**
3. **Check your answers.**

100 Square

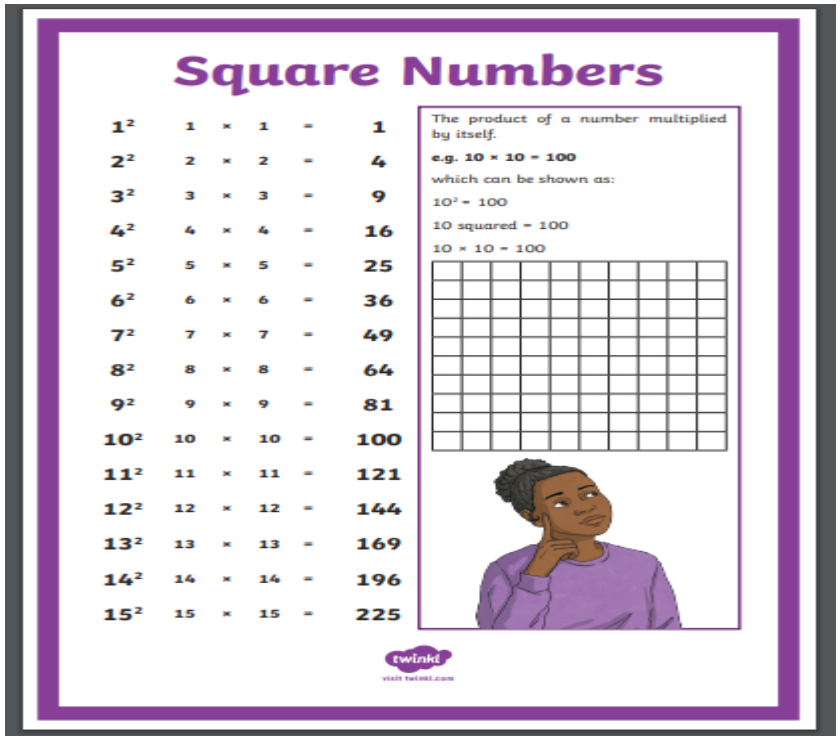

1	2	3	4	5	6	7	8	9	10
11	12	13	14	15	16	17	18	19	20
21	22	23	24	25	26	27	28	29	30
31	32	33	34	35	36	37	38	39	40
41	42	43	44	45	46	47	48	49	50
51	52	53	54	55	56	57	58	59	60
61	62	63	64	65	66	67	68	69	70
71	72	73	74	75	76	77	78	79	80
81	82	83	84	85	86	87	88	89	90
91	92	93	94	95	96	97	98	99	100

Square Numbers

1^2	1	×	1	=	1
2^2	2	×	2	=	4
3^2	3	×	3	=	9
4^2	4	×	4	=	16
5^2	5	×	5	=	25
6^2	6	×	6	=	36
7^2	7	×	7	=	49
8^2	8	×	8	=	64
9^2	9	×	9	=	81
10^2	10	×	10	=	100
11^2	11	×	11	=	121
12^2	12	×	12	=	144
13^2	13	×	13	=	169
14^2	14	×	14	=	196
15^2	15	×	15	=	225

The product of a number multiplied by itself.

e.g. 10 × 10 = 100

which can be shown as:

$10^2 = 100$

10 squared = 100

10 × 10 = 100

Year 6 Maths

Main activity

CANONBURY PRIMARY SCHOOL
Create, discover and succeed together

Task 1

Problem solving

Q1.

Tick the correct phrase to complete the sentence.

A number that is not prime is called a _____

- prime factor ☐
- square number ☐
- composite number ☐
- common factor ☐

Q2.

Write the two other **prime numbers** that multiply to make 165

5 × ☐ × ☐ = 165

Q3.

Any number can be written as a product of its prime factors, for example:

Task 2

Arithmetic

8	9 × 12 =
9	11 × 4 × 2 =
10	67.91 × 100 =
11	1932 – 851 =
12	$0.25 = \frac{?}{4}$
13	0.02 = ? %
14	5.55 ÷ 10 =

Task 3

Short Tasks

Task 1

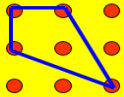

Finding all possibilities:

Draw as many different quadrilaterals as you can on a 3 × 3 dot grid.

One has been done for you.

Use a fresh grid for each new quadrilateral.

Repeats of similar quadrilaterals in a different orientation do not count.

There are 16 possibilities. Can you find them all?

Task 2

Adding to make twenty:

1	2	3
4	5	6
7	8	9

Add any four digits to make the total 20

There are 12 possible solutions - can you find the other 11?

Making twenty:

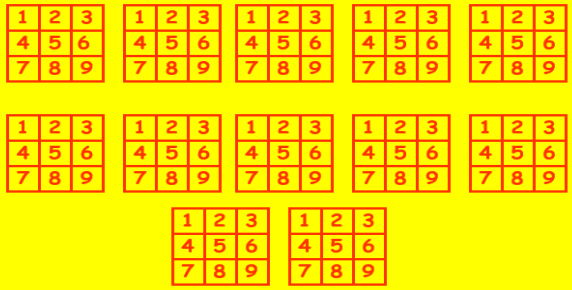

$20 = 2 \times 2 \times 5$

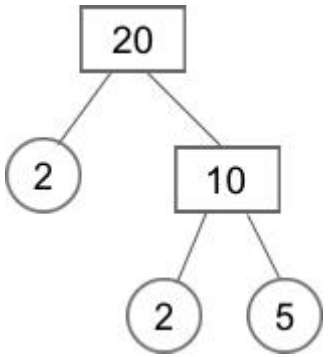

Write 90 as a product of its prime factors.

90 =

_____

Q4.

The three numbers missing from these boxes are all **prime numbers greater than 3**

Write in the missing **prime numbers**.

☐ × ☐ × ☐ = 1001