Canonbury Home Learning

3Year 1 Maths

Date: Friday 3.7.2020

Challenges

Try and do all 5 challenges

Challenge 1

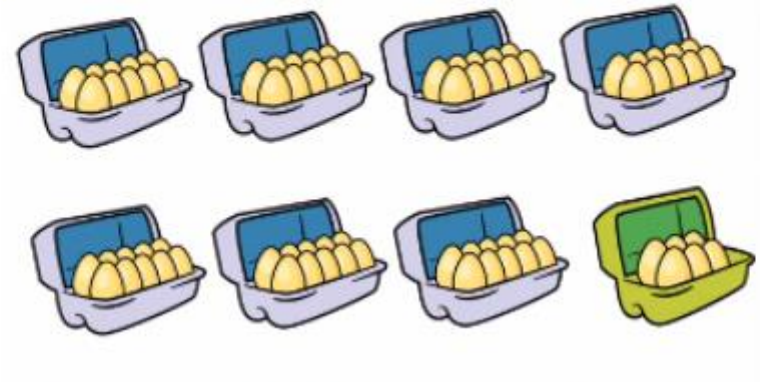

How many eggs?

Remember to count the amount of eggs in one blue box. Then you will know the amount of eggs that there are in the other blue boxes. You can then count each box by that amount. Remember to also count the eggs that are in the green box.

There are ☐ eggs altogether.

CANONBURY PRIMARY SCHOOL
Create, discover and succeed together

Challenge 2

Try completing the sentences.

91 has ☐ tens and 1 one

☐ has 8 tens and 3 ones

49 has ☐ tens and ☐ ones

☐ has 5 tens and 6 ones

Challenge 3

See if you can fill in and compare the numbers.

Have a go

Less than <

Greater than >

90 is 80

26 is 36

57 is 59

30 is 29

1	2	3	4	5	6	7	8	9	10
11	12	13	14	15	16	17	18	19	20
21	22	23	24	25	26	27	28	29	30
31	32	33	34	35	36	37	38	39	40
41	42	43	44	45	46	47	48	49	50
51	52	53	54	55	56	57	58	59	60
61	62	63	64	65	66	67	68	69	70
71	72	73	74	75	76	77	78	79	80
81	82	83	84	85	86	87	88	89	90
91	92	93	94	95	96	97	98	99	100

CANONBURY PRIMARY SCHOOL
Create, discover and succeed together

Challenge 4

Write in the symbol that makes the problem true.
>, < or =

1. 35 ☐ 52	2. 40 ☐ 74	3. 45 ☐ 30
4. 84 ☐ 77	5. 38 ☐ 64	6. 51 ☐ 39
7. 43 ☐ 43	8. 79 ☐ 28	9. 99 ☐ 89
10. 23 ☐ 22	11. 66 ☐ 77	12. 6 ☐ 16
13. 98 ☐ 89	14. 18 ☐ 18	15. 30 ☐ 49

Challenge 5

Compare the tens and units using the symbols < > =
Write the digits for each tens and ones.

e.g 21	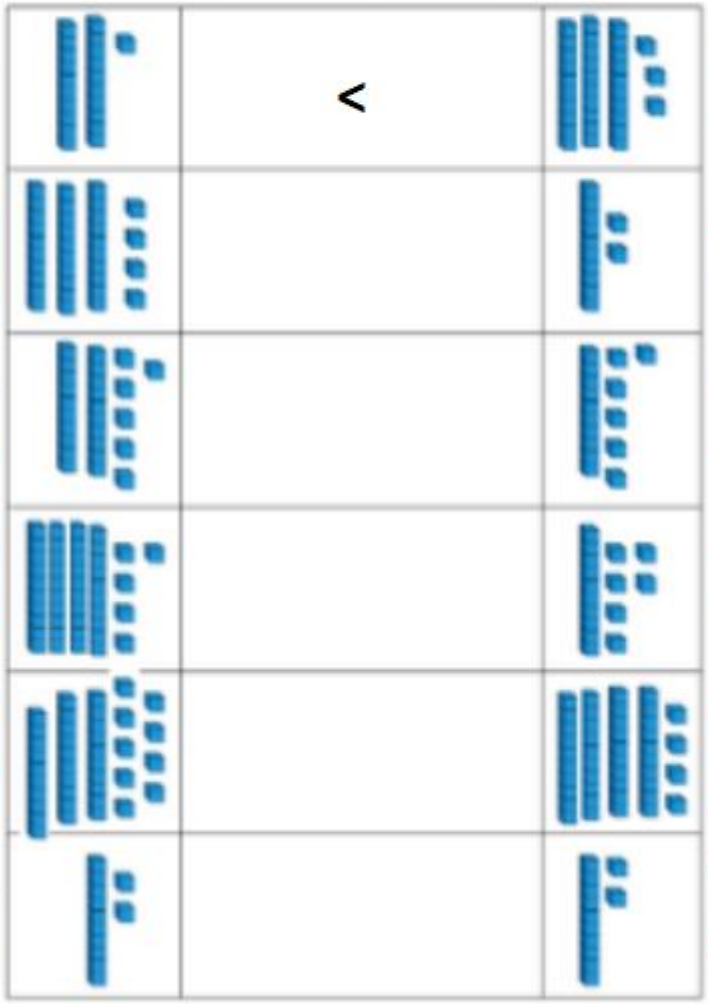	<	33
☐			☐
☐			☐
☐			☐
☐			☐
☐			☐