Canonbury Home Learning

**Year 1 Maths**

**Date: Tuesday 14.7.2020**

**LO: To tell the time to the half hour.**

**Watch the interactive video on White Rose Home Learning** https://whiterosemaths.com/homelearning/year-1/

Summer Term - Week 12 (w/c 13th July) Lesson 2 - Time to the half hour

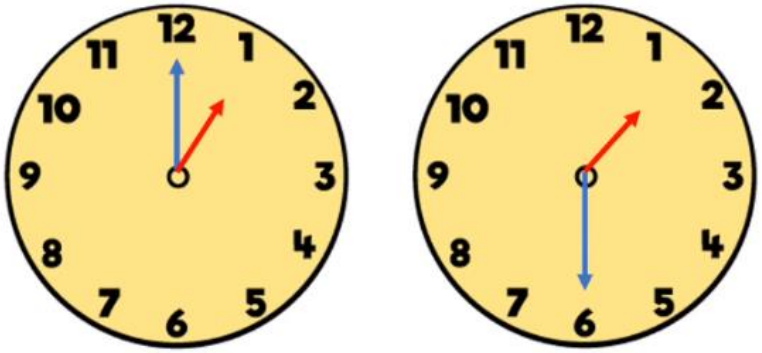

What is the same?

What is different?

**Success Criteria:**

| |
|---|
| 1. Watch the video and pause it to answer the questions. |
| 2. Please get permission from your adult and use a clock at home. |
| 3. Work with an adult and go through the different times of the day using half past. e.g. 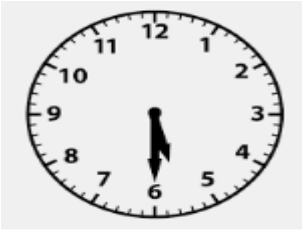 It is half past 5. |
| 4. Answer the questions on the worksheet. |

**Model**

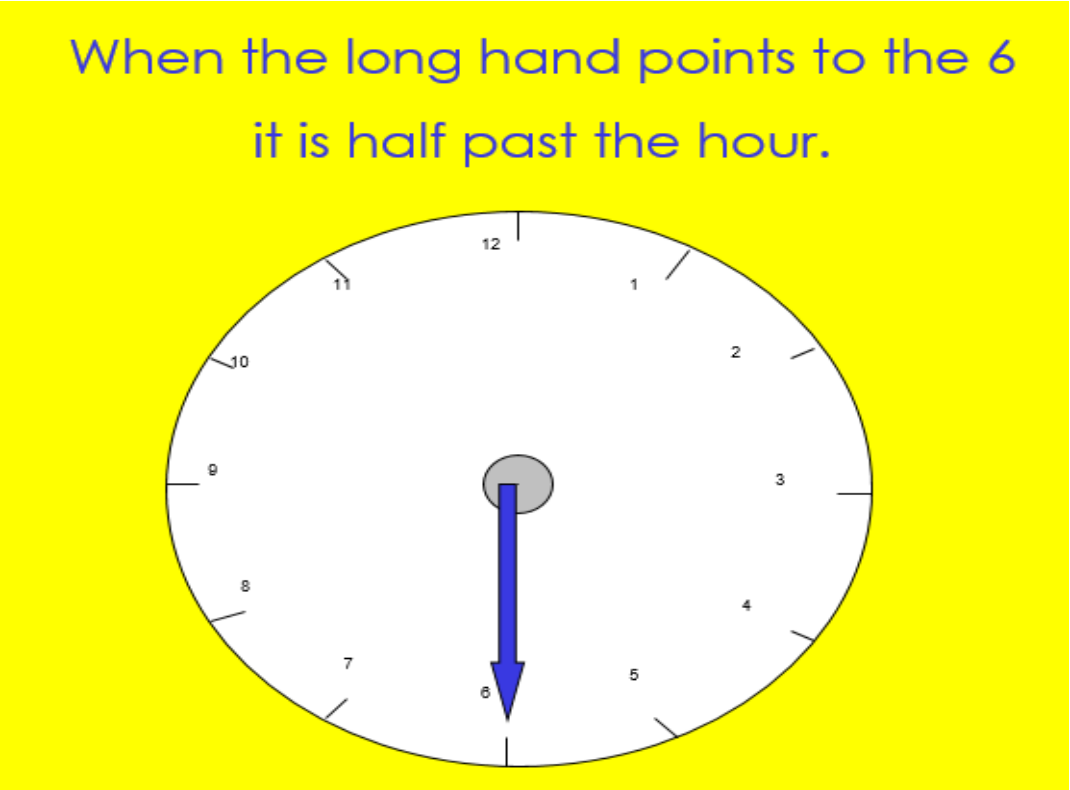
When the long hand points to the 6
it is half past the hour.
12
1
2
3
4
5
6
7
8
9
10
11

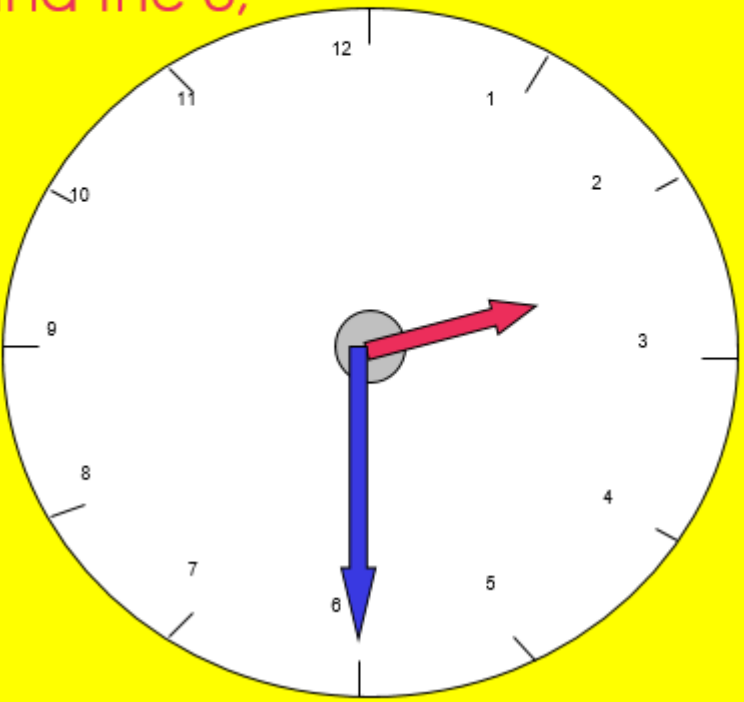

If the long hand is pointing to the 6

and the short hand is pointing

between the 2 and the 3,

what time is it?

It is half past 2

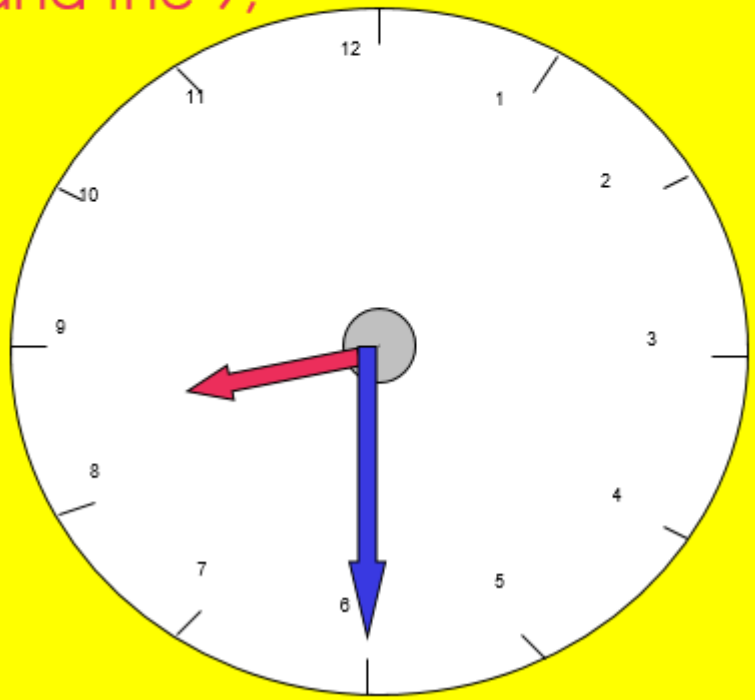

If the long hand is pointing to the 6

and the short hand is pointing

between the 8 and the 9,

What time is it?

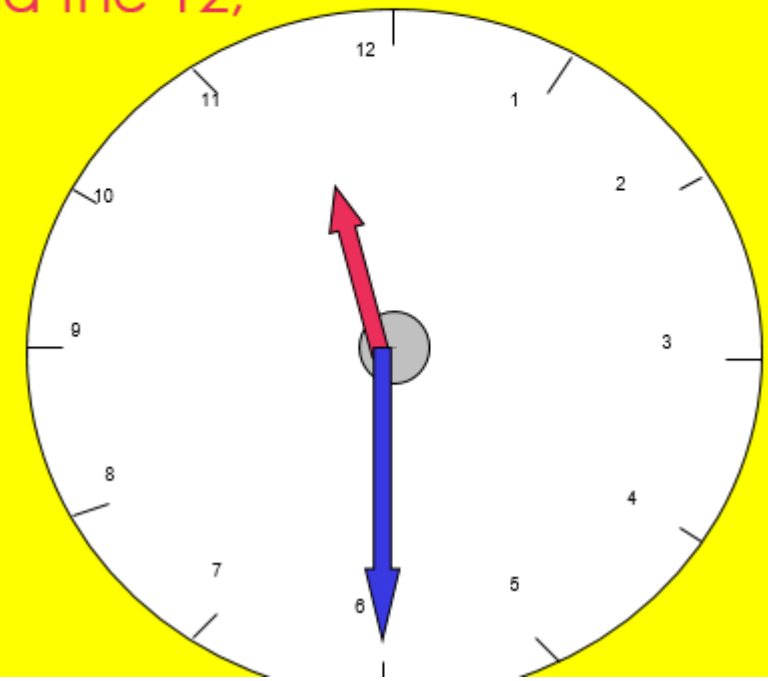

If the long hand is pointing to the 6

and the short hand is pointing

between the 11 and the 12,

what time is it?

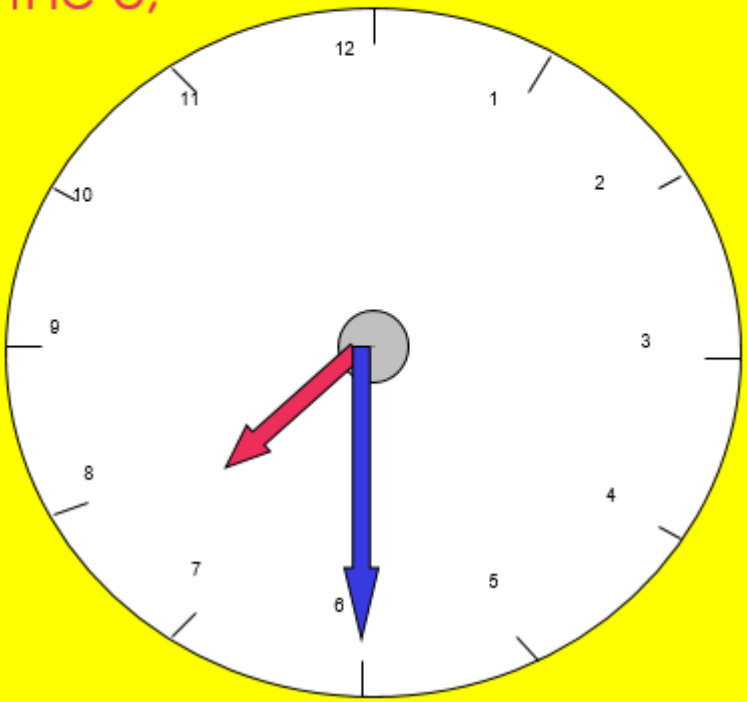

If the long hand is pointing to the 6

and the short hand is pointing

between the 7 and the 8,

what time is it?

Canonbury Home Learning

**Try and do all 4 questions**

CANONBURY PRIMARY SCHOOL
Create, discover and succeed together

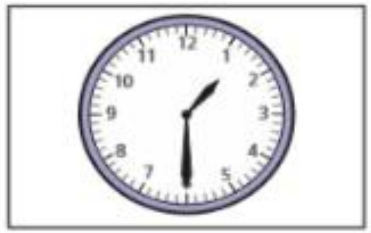

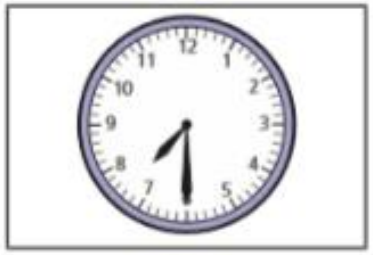

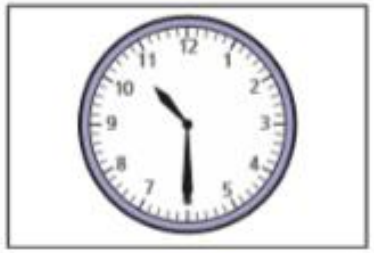

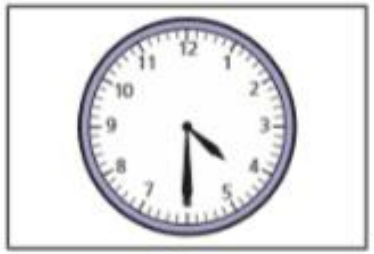

1 Match the clocks to the times.

half past 7

half past 10

half past 1

half past 4

**2** Match the clocks to the times.

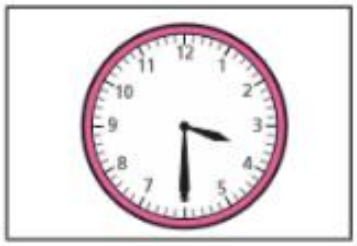

8 o'clock

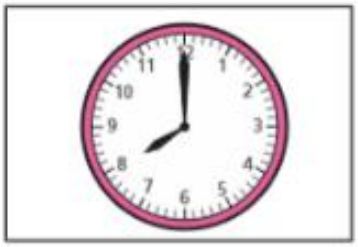

half past 8

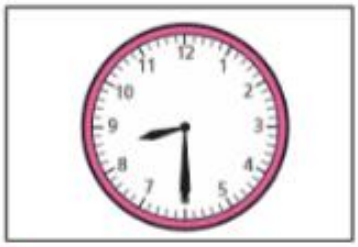

half past 3

**3**

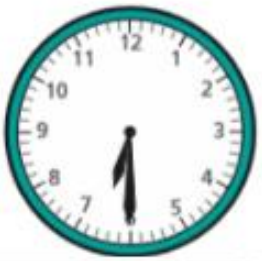

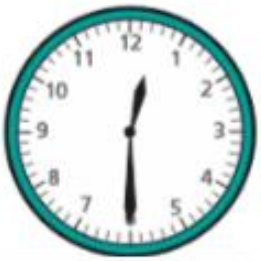

Tick the time that matches the clock.

6 o'clock

half past 6

6 o'clock

half past 12

**4** Complete the pattern.

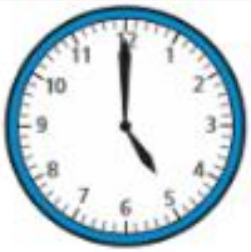

5 o'clock

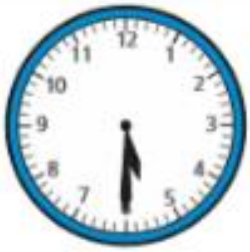

half past _____

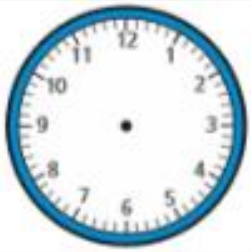

6 o'clock

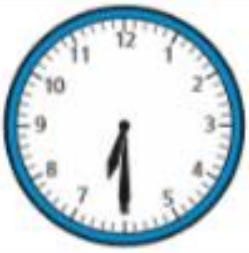

half past _____

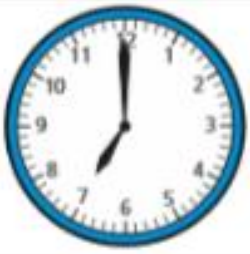

_____ o'clock

What time comes next?