Canonbury Home Learning
Year 3 Maths
Steppingstone activity

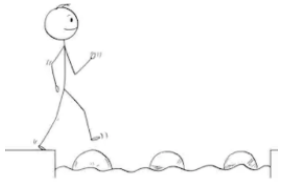

Lesson 23
LO: To sort 2D shapes ANSWERS

Task 1:

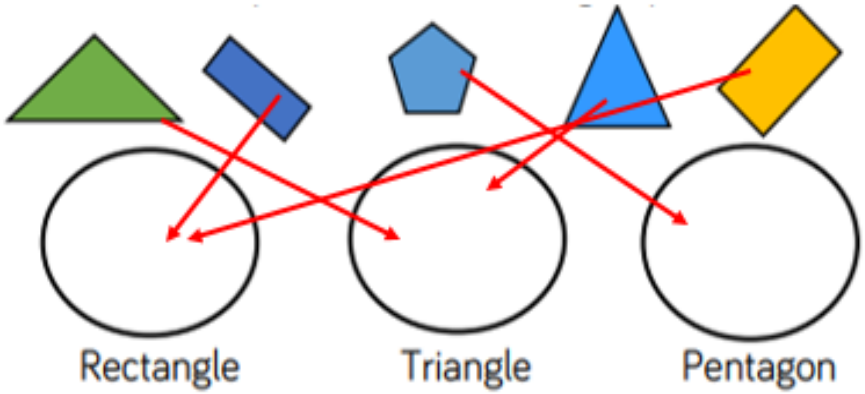

Sort these 2-D shapes into the correct group

Task 2: Use the shape pictures at the top of the page or use the objects from your 2D shape hunt.

Which shapes could belong to each group?

4 sides	Not 4 sides
Square Rectangle Rhombus Parallelogram Kite Trapezium	Circle Triangle Pentagon Hexagon Octagon

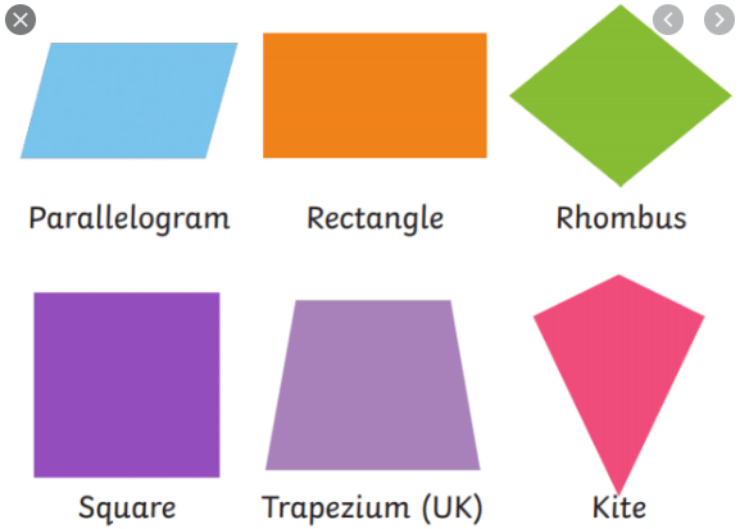

Don't worry if you didn't name these 4 sided shapes – they are new names, but why not learn them now?!

Canonbury Home Learning

Year 3 Maths

Lesson 23 ANSWERS

LO: To recognise and describe 2D shapes

Success Criteria:

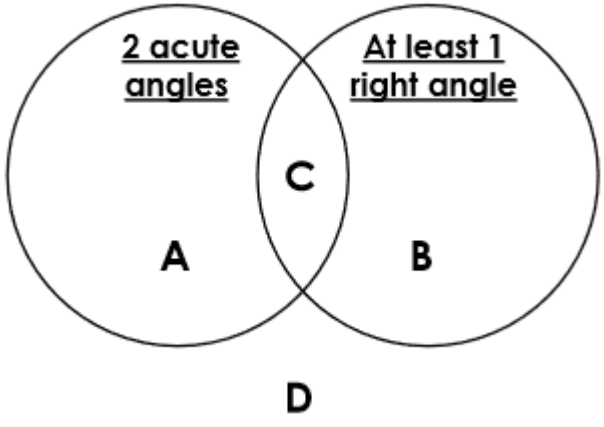

Now you try: Draw a shape which could represent each letter in the Venn diagram:

Possible answers could be:

A – trapezium

B – square

C – right-angled triangle

D – hexagon

Canonbury Home Learning

Year 3 Maths - Main activity ANSWERS

Complete at least 2 columns, more if you can!

Task 1

Practice

Draw a shape which could represent each letter in the Venn diagram below:

Possible answers

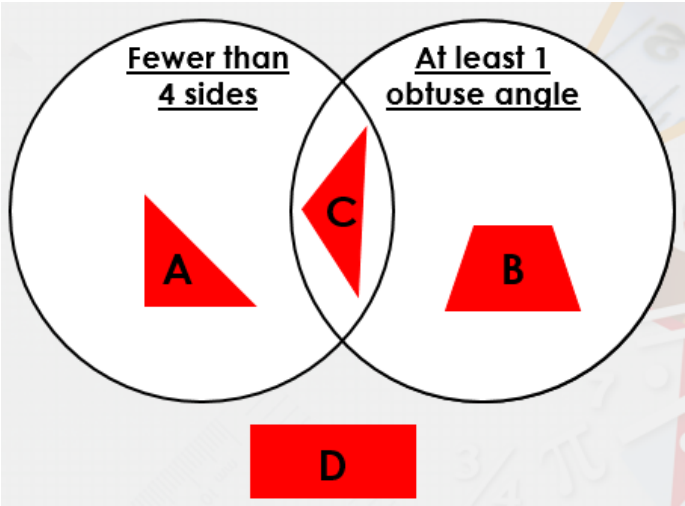

Task 2

Practice

Draw at least one shape in each section of the diagram:

Possible answers

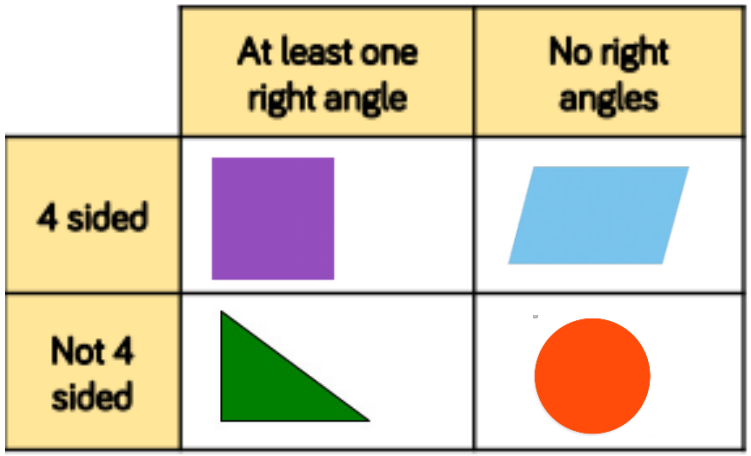

Task 3

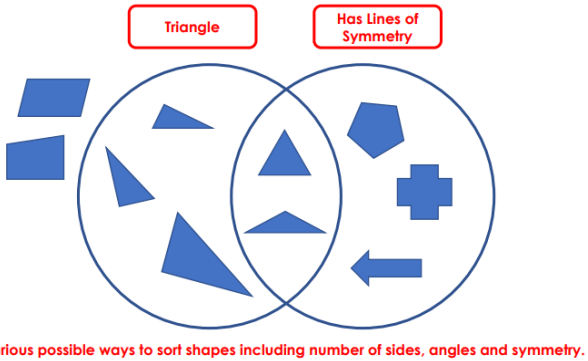

Reasoning

Always, sometimes, never?

Quadrilaterals do not have acute angles.

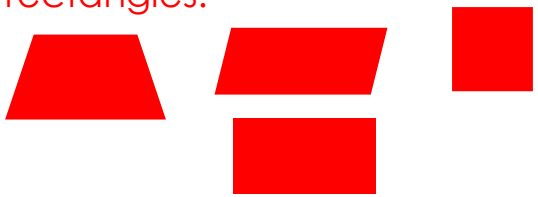

Sometimes because some quadrilaterals have acute angles such as trapeziums or parallelograms. However some quadrilaterals do not have acute angles such as squares and rectangles.