Canonbury Home Learning

Year 4/5 Maths

Summer week 7 Lesson 4 – 11.06.20

Starter

Mild – complete questions 1-4 and 11-14

Double each of the following numbers:

1) 780 = 1560

2) 290 = 580

3) 2480 = 4960

4) 3840 = 7680

5) 12630 = 25,260

6) 5.6 = 11.2

7) 2.75 = 5.5

8) 9.72 = 19.44

9) 6.85 = 13.7

10) 5.92 = 11.84

Find half of the following numbers:

11) 880 = 440

12) 450 = 225

13) 2150 = 1075

14) 7670 = 3,835

15) 3560 = 1780

16) 16.5 = 8.25

17) 7.68 = 3.84

18) 15.72 = 7.86

19) 11.5 = 5.75

20) 7.38 = 3.69

Canonbury Home Learning

Year 4/5 Maths

Steppingstone activity

Summer week 7 Lesson 4 – 11.06.20

LO: Reason about graphs.

Success Criteria:

1. Read the question carefully twice.
2. Decide what calculation it needs
3. Remember to explain WHY in your answer

Model

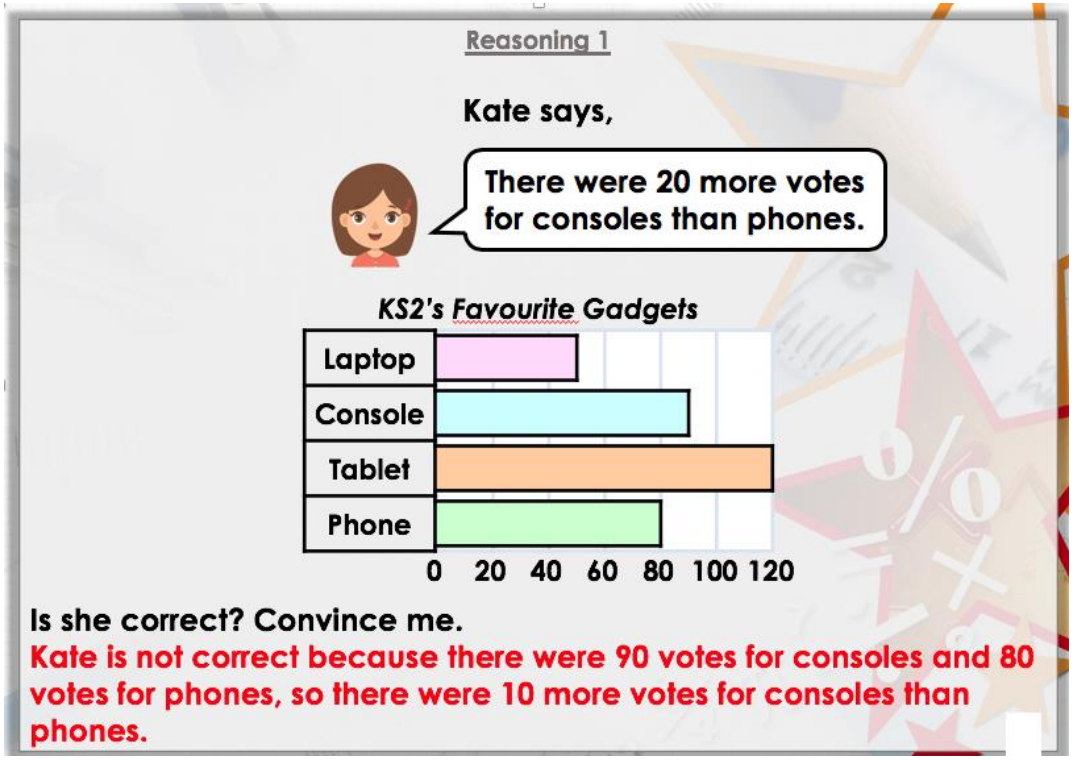

CANONBURY PRIMARY SCHOOL
Create, discover and succeed together

1a. Georgia is not correct because there are 12 ducks and 3 squirrels, so there are 9 more ducks than squirrels.

2a. A is the odd one out because it is incorrect. Fourteen houses were sold altogether.

3a.

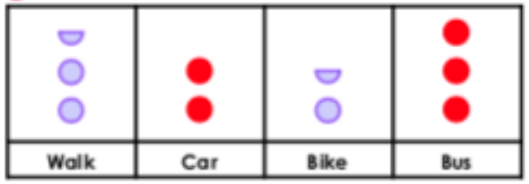

1b. Frankie is not correct because there are 8 votes for sci-fi and 4 votes for mystery, so there are 4 more votes for sci-fi than mystery.

2b. A is the odd one out because it is incorrect. The most common bird in the garden was the pigeon.

3b.

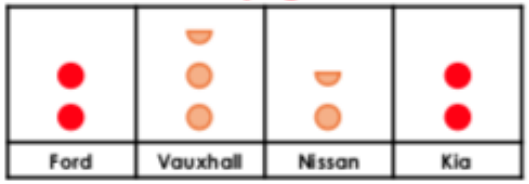

1a.

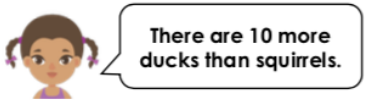

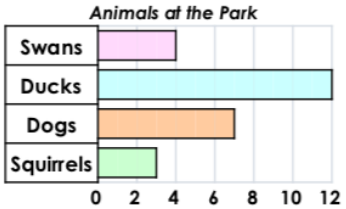

Georgia says,

Is she correct? Convince me.

1b.

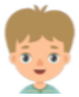

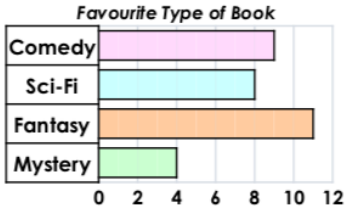

Frankie says,

Is he correct? Convince me.

3a.

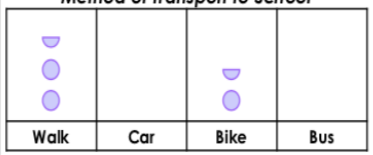

Fill in the missing data.

More children travel by car than bike but fewer children go in the car than walk.

Two more children travel by bus than car.

Method of Transport to School

= 2 votes

3b.

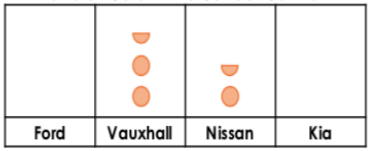

Fill in the missing data.

There are more Fords than Nissans but fewer Fords than Vauxhalls.

There is 1 more Kia than Nissans.

Make of Cars in the School Car Park

= 2 cars

2a. Circle the odd one out of A, B and C.

Day	Houses Sold
Friday	2
Saturday	6
Sunday	5
Monday	1

A. Ten houses were sold altogether.
B. Most of the houses were sold on the Saturday.
C. 1 house was sold on Monday.

Explain your reasoning.

2b. Circle the odd one out of A, B and C.

Birds in the Garden	Number Counted
Robin	1
Pigeon	6
Magpie	3
Sparrow	5

A. The most common bird in the garden was the robin.
B. There were 15 birds altogether.
C. The robin was the least common bird.

Explain your reasoning.

Canonbury Home Learning

Year 4/5 Maths Summer week 7 Lesson 4 – 11.06.20

LO: Reason about graphs.

Success Criteria:

1. Read the question carefully twice.
2. Decide what calculation it needs
3. Remember to explain WHY in your answer

Model:

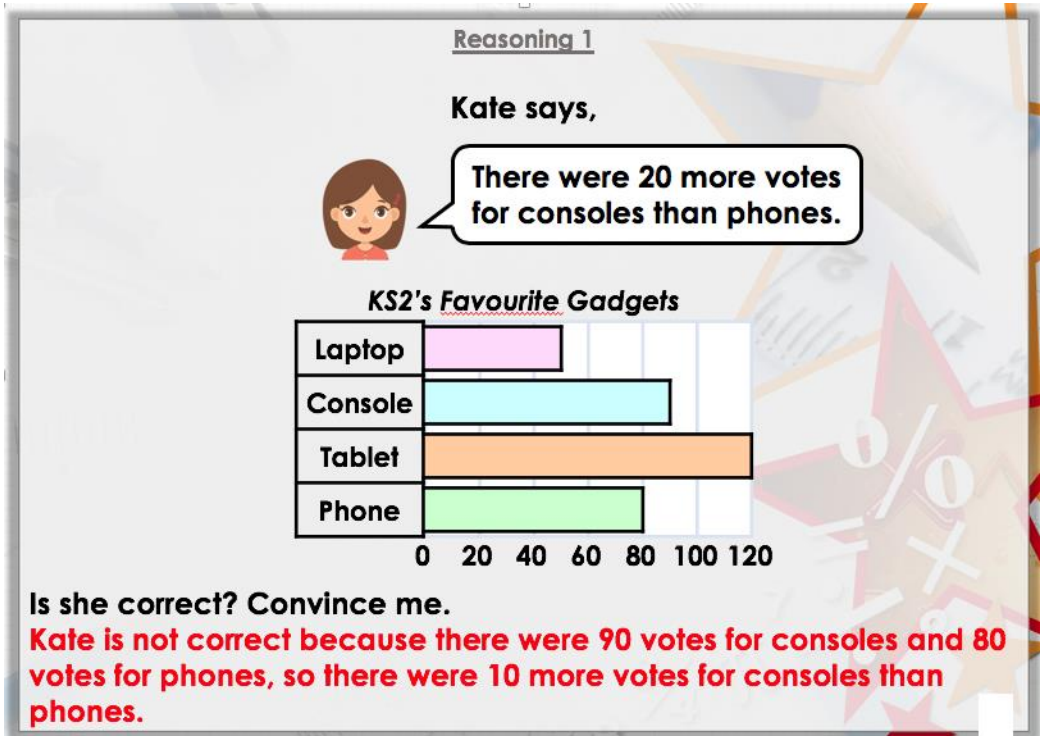

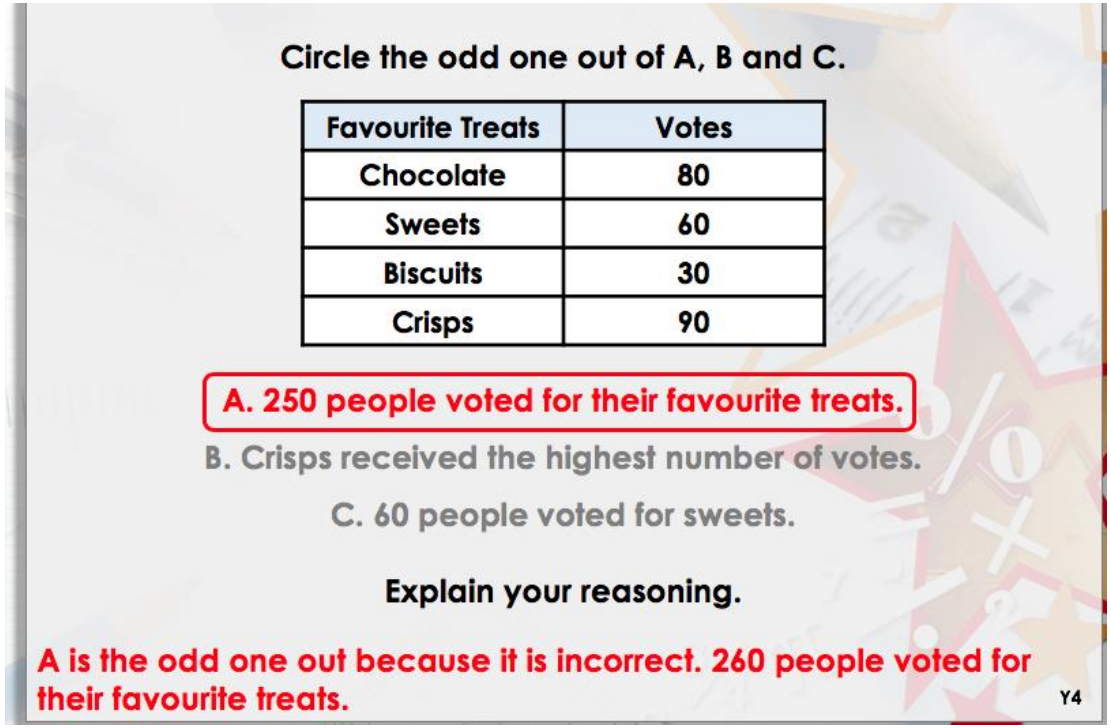

Canonbury Home Learning

Year 4/5 Maths

Summer week 7 Lesson 2 – 11.06.20

Task 1-Mild

4a. Melissa is not correct because there are 90 parsnips and 60 leeks, so there are 30 more parsnips than leeks.

5a. B is the odd one out because it is incorrect. Most of the children live 1 – 2km away.

6a.

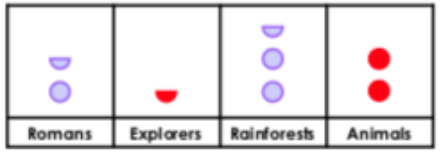

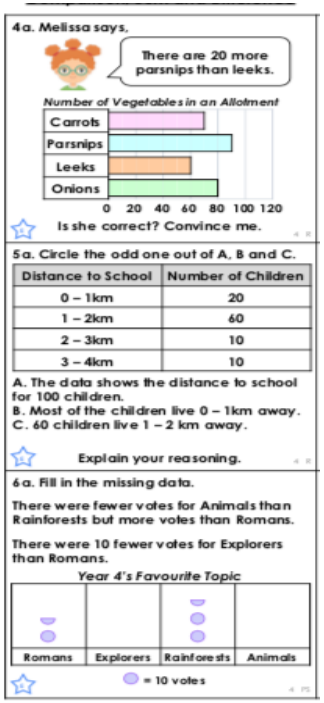

Task 2 - Spicy

Greater Depth

7a. Sarah is not correct because 10 people walk over 9km a day and 25 people walk between 5 and 7km a day so 15 fewer people walk over 9km a day than between 5 and 7km.

8a. A is the odd one out because it is incorrect. 60 snacks were sold at the tuck shop altogether.

9a.

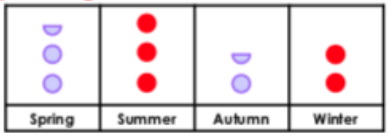

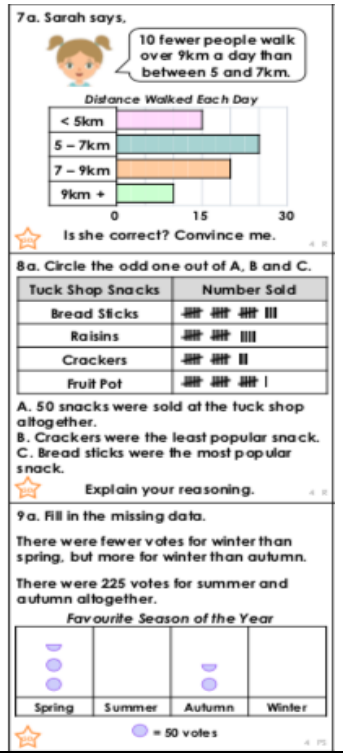

Task 3- Red Hot

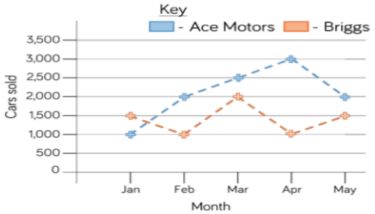

The graph shows the number of cars sold by two different companies.

- How many more cars did Ace Motors sell than Briggs in April?
- From January to March, how many cars did each company sell? Who sold more? How many more did they sell?
- Crooks Motors sold 250 more cars than Briggs each month. Plot Crooks Motors' sales on the graph.

2,000

Ace 5,500
Briggs 4,500
Difference of 1,000
Ace sold more.

Points on graph are all half an interval up from Briggs.

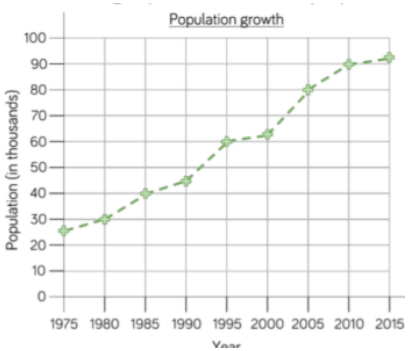

What was the population in 1985?

How much did the population grow between 1990 and 2010?

When was the population double the population of 1985?

40,000

45,000

2005